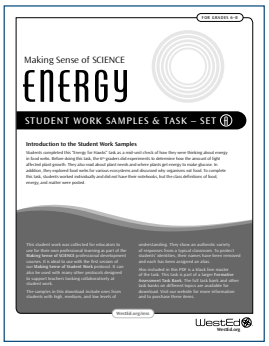

Making Sense of SCIENCE

Energy: Student Work Samples & Task A

for Grades 6–8

Kirsten R. Daehler and Jennifer Folsom

- Jump to document
- Find companion materials
- Learn more about Making Sense of SCIENCE
- Browse the WestEd bookstore
- Visit WestEd.org

RECOMMENDED CITATION:

Daehler, K., and Folsom, J. (2014). Making Sense of SCIENCE Energy: Student Work Stamples & Task A. San Francisco: WestEd. Retrieved from: http://www.WestEd.org/mssenergystudentsample

About WestEd

WestEd, a national nonpartisan, nonprofit research, development, and service agency, works with education and other communities to promote excellence, achieve equity, and improve learning for children, youth, and adults. WestEd has 15 offices nationwide, from Washington and Boston to Arizona and California. Its corporate headquarters are in San Francisco.

Areas of Work

- College & Career
- Early Childhood Development & Learning
- English Language Learners
- Health, Safety, & Well-Being
- Literacy
- Schools, Districts, & State Education Systems
- Science, Technology, Engineering, & Mathematics
- Special Education
- Standards, Assessment, & Accountability
- Teachers & Leaders

Limited Electronic Distribution Rights

This document is protected by copyright law as indicated in a notice appearing later in this work. Users of this PDF task bank may print, copy, and use the materials for personal, noncommercial use and for the sole purpose of student assessment and informing instruction. Users may also download files to multiple personal devices but are prohibited from posting the files to third-party servers or websites. For additional permission, please visit www.WestEd.org/permissions or email permissions@WestEd.org.

FOR GRADES 6–8

Making Sense of SCIENCE

ENERGY

STUDENT WORK SAMPLES & TASK – SET A

Introduction to the Student Work Samples

Students completed this "Energy for Hawks" task as a mid-unit check of how they were thinking about energy in food webs. Before doing this task, the 6th graders did experiments to determine how the amount of light affected plant growth. They also read about plant needs and where plants get energy to make glucose. In addition, they explored food webs for various ecosystems and discussed why organisms eat food. To complete this task, students worked individually and did *not* have their notebooks, but the class definitions of food, energy, and matter were posted.

This student work was collected for educators to use for their own professional learning as part of the **Making Sense of SCIENCE** professional development courses. It is ideal to use with the first session of our **Making Sense of Student Work** protocol. It can also be used with many other protocols designed to support teachers looking collaboratively at student work.

The samples in this download include ones from students with high, medium, and low levels of understanding. They show an authentic variety of responses from a typical classroom. To protect students' identities, their names have been removed and each has been assigned an alias.

Also included in this PDF is a black line master of the task. This task is part of a larger **Formative Assessment Task Bank.** The full task bank and other task banks on different topics are available for download. Visit our website for more information and to purchase these items.

Copyright © 2014 WestEd. All rights reserved.

WestEd is a national nonpartisan, nonprofit research, development, and service agency that works with education and other communities to promote excellence, achieve equity, and improve learning for children, youth, and adults.

Name:

ENERGY FOR HAWKS

TASK A

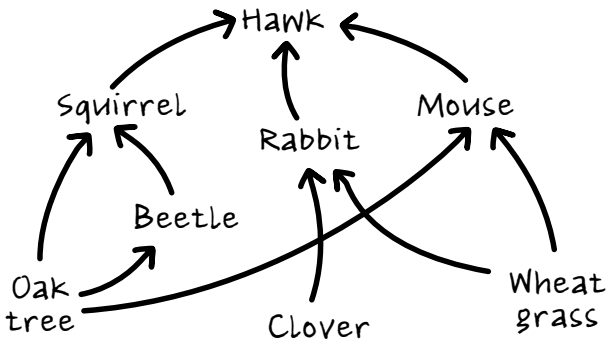

1 Put a ✓ next to things that provide energy to hawks.

_____ sun	_____ squirrel	_____ wheat grass
_____ beetle	_____ water	_____ air
_____ rabbit	_____ clover	_____ oak tree

2 Describe the "rule" or reasoning you used to decide which things provide energy to hawks. Use the back of this page if you need more room to write or draw.

_____

_____

_____

_____

_____

©2014 WestEd. All rights reserved.

©2014 WestEd. All rights reserved.

Name: **Apu**

ENERGY FOR HAWKS

TASK A

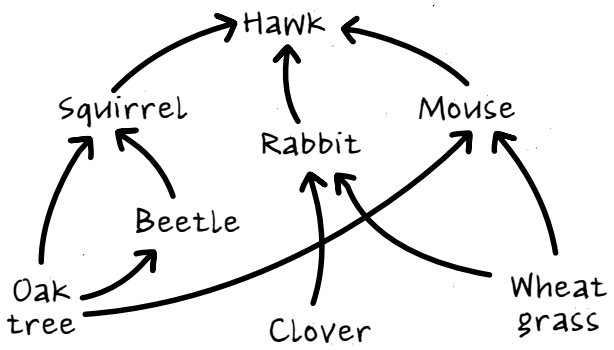

1 Put a ✓ next to things that provide energy to hawks.

✓ sun	✓ squirrel	✓ wheat grass
✓ beetle	✓ water	✓ air
✓ rabbit	✓ clover	✓ oak tree

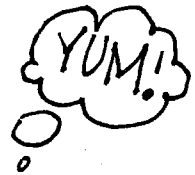

2 Describe the "rule" or reasoning you used to decide which things provide energy to hawks. Use the back of this page if you need more room to write or draw.

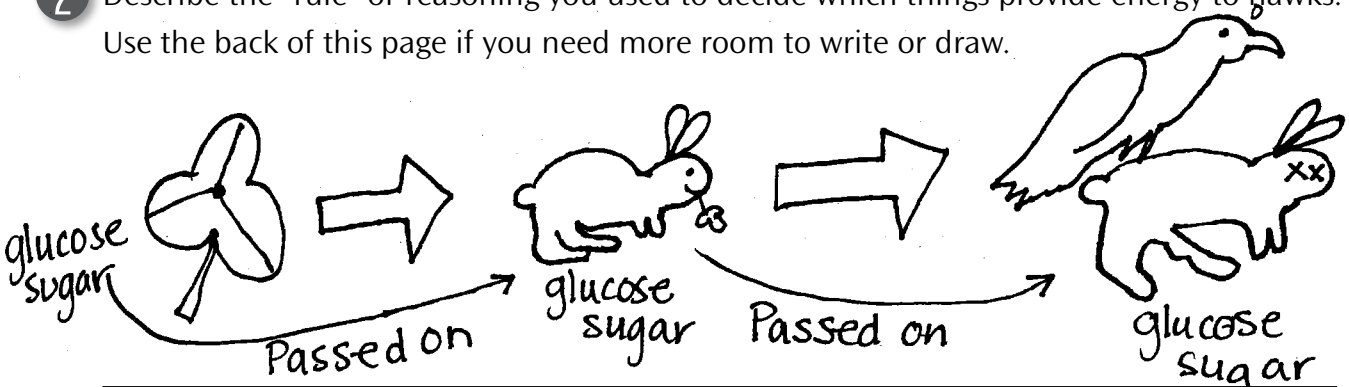

No animal can live on meat only. This is why all of the above give energy to the hawk. The rabbit eats the clover, gaining the Photosynthesis sugars made by the plant. When the rabbit is eaten by the hawk, the sugars are passed on once again

©2014 WestEd. All rights reserved.

Name: **Barry**

ENERGY FOR HAWKS

TASK A

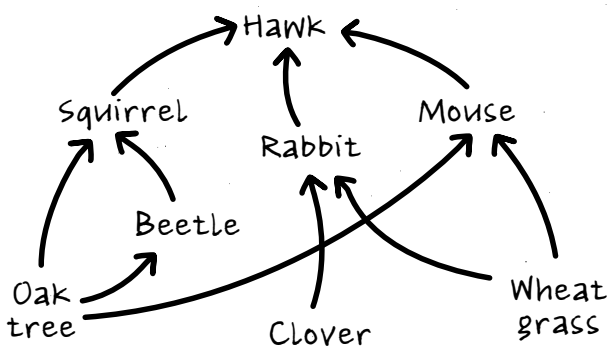

1 Put a ✓ next to things that provide energy to hawks.

✓ sun	✓ squirrel	✓ wheat grass
✓ beetle	✓ water	✓ air
✓ rabbit	✓ clover	✓ oak tree

2 Describe the "rule" or reasoning you used to decide which things provide energy to hawks. Use the back of this page if you need more room to write or draw.

I checked everything because the Hawk eats the squirrel, rabbit and mouse since these eat everything else, the Hawk gets thier nutrients too. And the sun, water, and air provide energy for them too because he needs those to survive.

©2014 WestEd. All rights reserved.

Name: **Chris**

ENERGY FOR HAWKS

TASK A

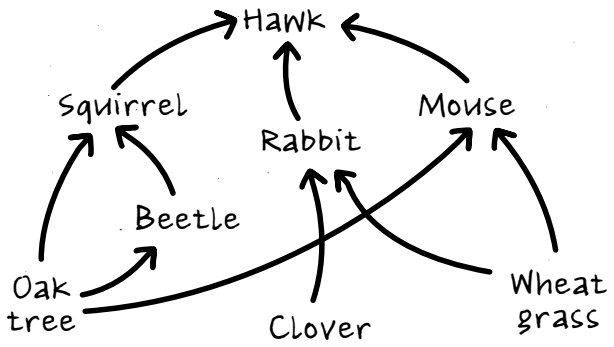

1 Put a ✓ next to things that provide energy to hawks.

✓ sun	____ squirrel	✓ wheat grass
____ beetle	____ water	____ air
____ rabbit	✓ clover	✓ oak tree

2 Describe the "rule" or reasoning you used to decide which things provide energy to hawks. Use the back of this page if you need more room to write or draw.

Well, if you think about it the Robbit Itself isn't giving energy to the Hawk. The Clovers and Wheat grass and Oak trees are giving them energy. If it werent for the sun there wouldnt be any energy in the first place.

©2014 WestEd. All rights reserved.

Name: **Deanna**

ENERGY FOR HAWKS

TASK A

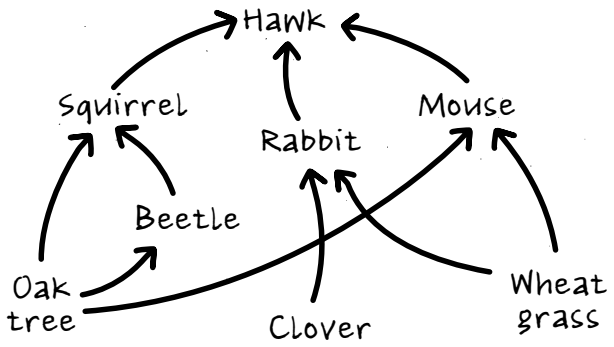

1 Put a ✓ next to things that provide energy to hawks.

✓ sun	✓ squirrel	✓ wheat grass
✓ beetle	✓ water	✓ air
✓ rabbit	✓ clover	✓ oak tree

2 Describe the "rule" or reasoning you used to decide which things provide energy to hawks. Use the back of this page if you need more room to write or draw.

Water → Hawk ← Air

Sun → Producers → consumers → Hawk

Sun → Hawk

The sun gives energy to the producers, clovers, wheat grass, and oaktree. From there, it is passed to the beetle, squirrel, rabbit and mouse. After that the sun's energy is passed the hawk from from the animals that ate the producer. The hawk can't live without air and ~~matter~~ water, so that also provides him energy.

©2014 WestEd. All rights reserved.

Name: Ellis

ENERGY FOR HAWKS

TASK A

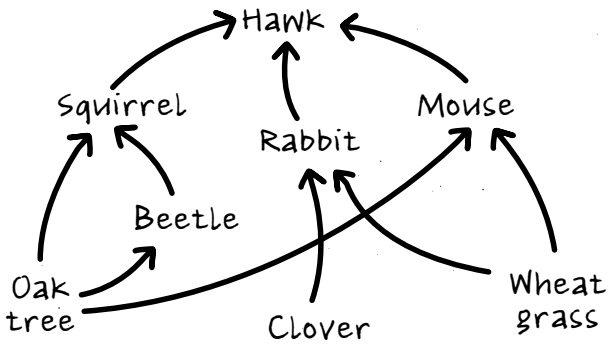

1 Put a ✓ next to things that provide energy to hawks.

✓ sun	✓ squirrel	✓ wheat grass
✓ beetle	water	air
✓ rabbit	✓ clover	✓ oak tree

2 Describe the "rule" or reasoning you used to decide which things provide energy to hawks. Use the back of this page if you need more room to write or draw.

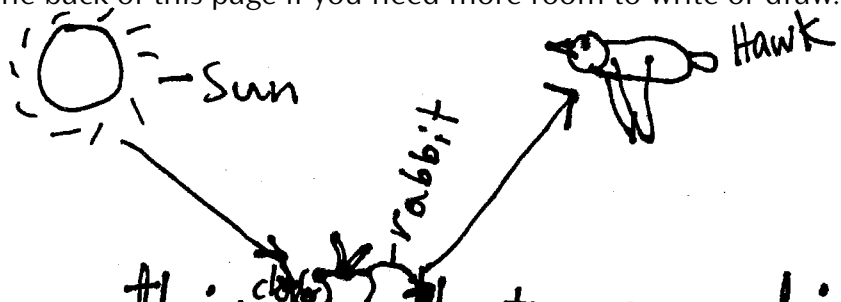

Anything something that supplies energy to to another to the Hawk. The sun is the main source wich leads to the clover then the rabbit and so on. the sun gives it the plight the clover stores it wich goes to the rabbit then hawk.

©2014 WestEd. All rights reserved.

Name: Frank

ENERGY FOR HAWKS

TASK A

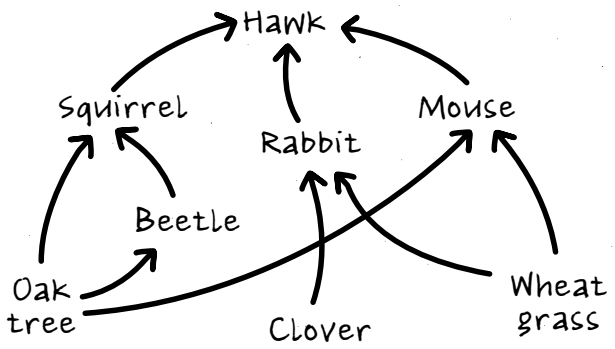

1 Put a ✓ next to things that provide energy to hawks.

✓ sun	✓ squirrel	✓ wheat grass
✓ beetle	water	air
✓ rabbit	✓ clover	✓ oak tree

2 Describe the "rule" or reasoning you used to decide which things provide energy to hawks. Use the back of this page if you need more room to write or draw.

The organisms all have energy in them, and they are eaten by the hawk. The water and air aren't consumed to provide energy, they are merely building blocks.

©2014 WestEd. All rights reserved.

Name: **Gerardo**

ENERGY FOR HAWKS

TASK A

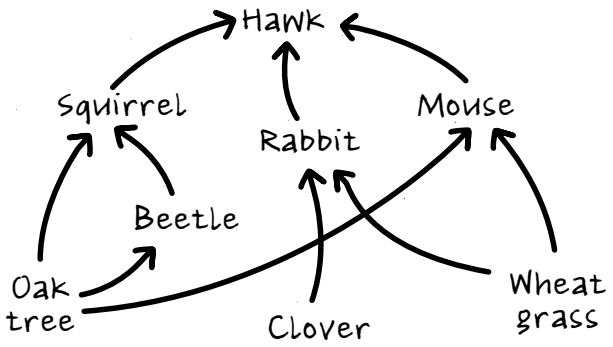

1 Put a ✓ next to things that provide energy to hawks.

____ sun	✓ squirrel	✓ wheat grass
✓ beetle	____ water	____ air
✓ rabbit	✓ clover	✓ oak tree

2 Describe the "rule" or reasoning you used to decide which things provide energy to hawks. Use the back of this page if you need more room to write or draw.

The Hawk feeds on squirrels, rabbits and mice.
The squirrel eats the beetle and the oak tree.
The rabbit eats the clover and wheat grass.
The mouse eats wheat grass and the oak tree.
This means that the hawk is a secondary consumer, to the beetle, oak tree, clover, and wheat grass.

©2014 WestEd. All rights reserved.

Name: **Henry**

ENERGY FOR HAWKS

TASK A

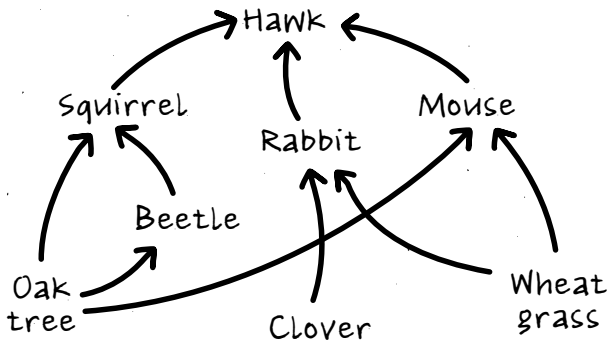

1 Put a ✓ next to things that provide energy to hawks.

_____ sun	✓ squirrel	_____ wheat grass
_____ beetle	_____ water	_____ air
✓ rabbit	_____ clover	_____ oak tree

2 Describe the "rule" or reasoning you used to decide which things provide energy to hawks. Use the back of this page if you need more room to write or draw.

The hawk only gets energy from its food, which is the squirrel, the rabbit and the mouse. It does not get energy from the oak tree because it does not eat it. Through the sun is the basis for the energy, it does not produce energy for the consumers, just producers.

©2014 WestEd. All rights reserved.

Name: Isabelle

ENERGY FOR HAWKS

TASK A

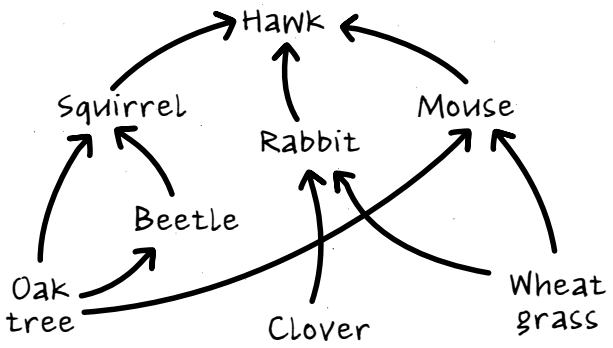

1 Put a ✓ next to things that provide energy to hawks.

✓ sun	✓ squirrel	✓ wheat grass
✓ beetle	✓ water	✓ air
✓ rabbit	✓ clover	✓ oak tree

2 Describe the "rule" or reasoning you used to decide which things provide energy to hawks. Use the back of this page if you need more room to write or draw.

I checked all of the sources because the hawk only eats three things: squirrel, rabbit, and the mouse. However, the oak tree, sun, beetle, clover, water, wheat grass, and air, provide energy for the rabbit, squirrel, and mouse. Without those things these three animals would die and then the hawk wouldn't have anything to eat either. When the hawk eats these animals, it is getting energy from everything else too!

©2014 WestEd. All rights reserved.

Name: Jackie

ENERGY FOR HAWKS

TASK A

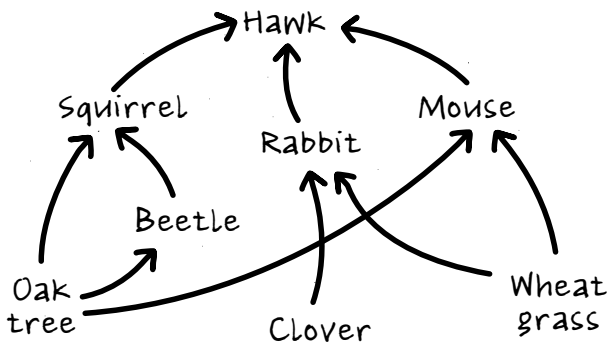

1 Put a ✓ next to things that provide energy to hawks.

_____ sun	✓ squirrel	_____ wheat grass
_____ beetle	_____ water	_____ air
✓ rabbit	_____ clover	_____ oak tree

2 Describe the "rule" or reasoning you used to decide which things provide energy to hawks. Use the back of this page if you need more room to write or draw.

I knew the rabbit and the squirrel gave the hawk energy because the hawk eats them. I know that because there are arrows pointing from the animals to the hawk. The arrows showed the transfered energy between the two.

©2014 WestEd. All rights reserved.